Find $\frac{1}{2}$

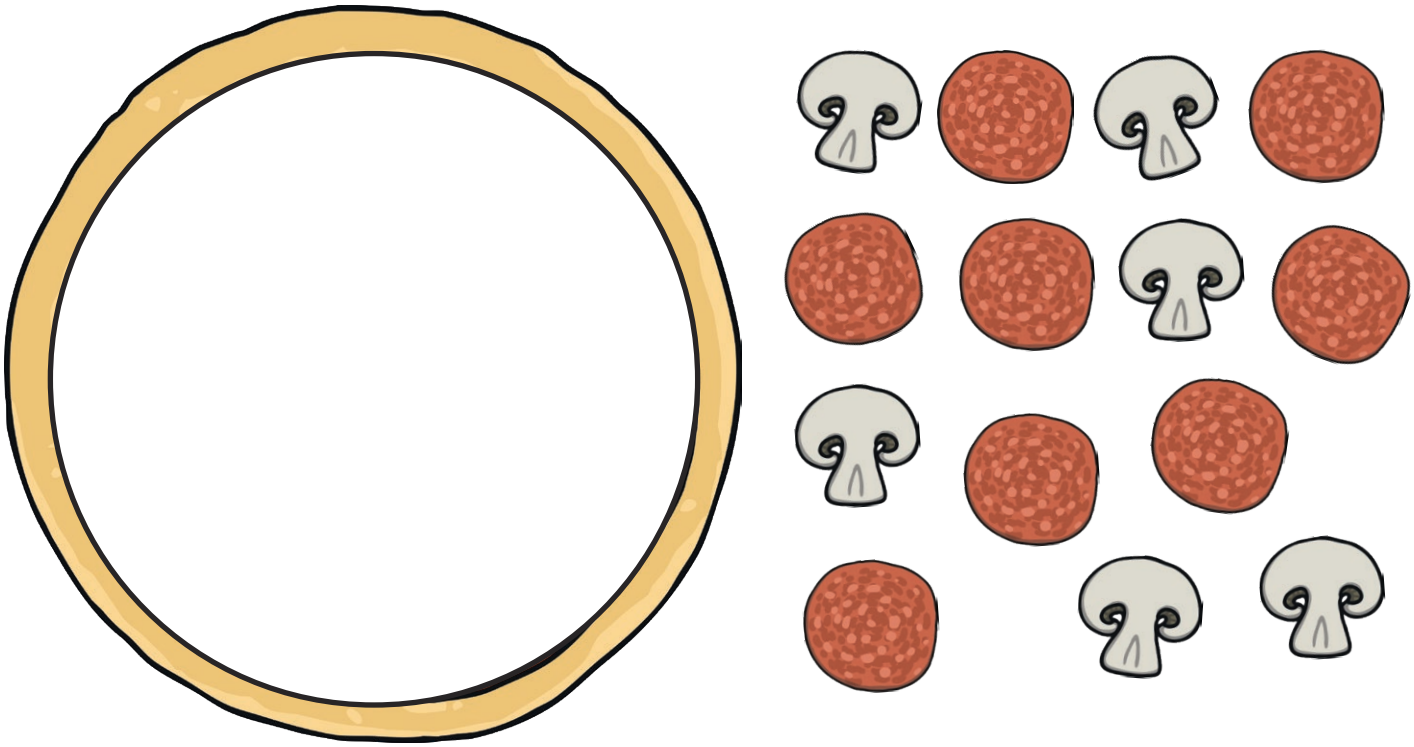

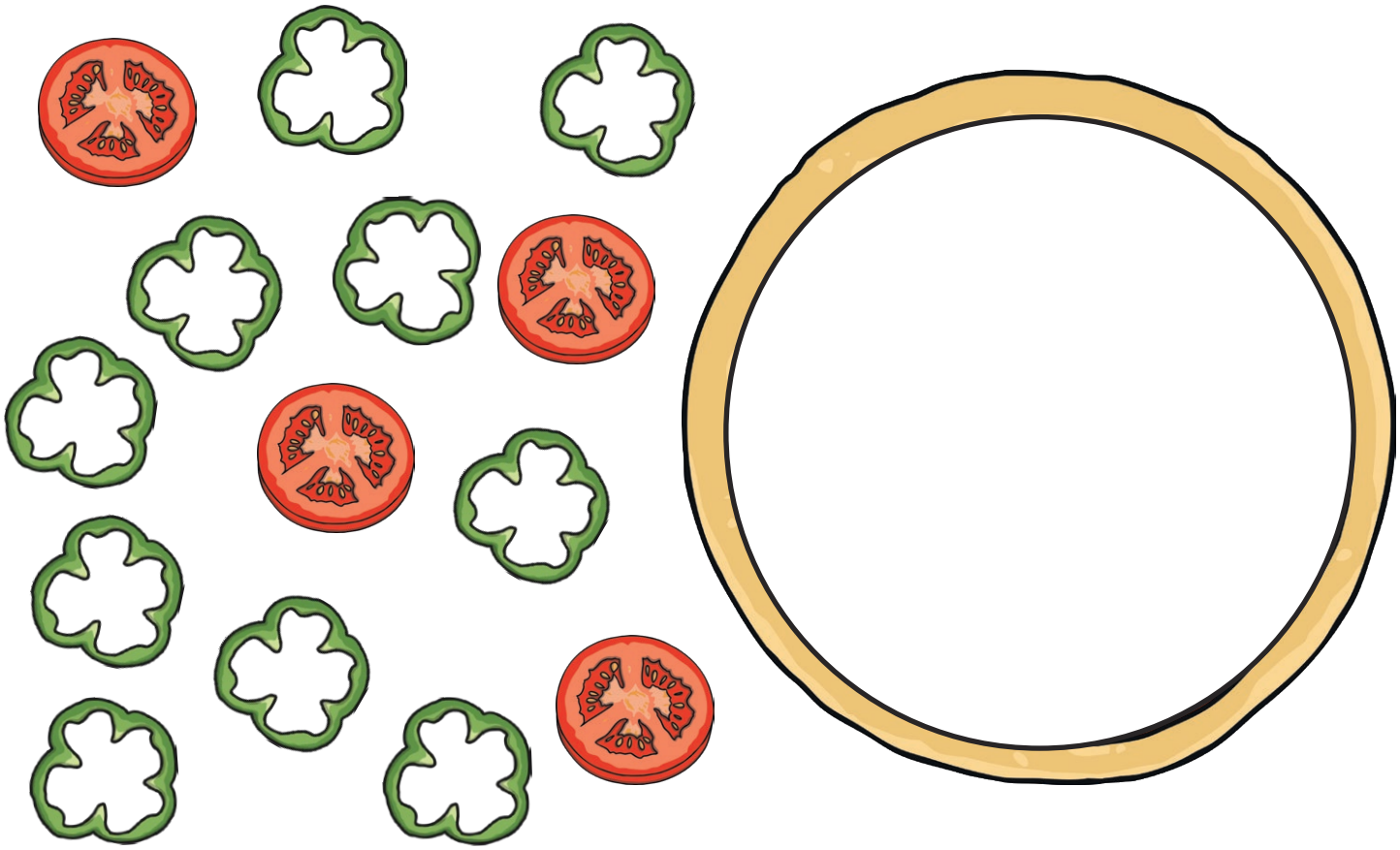

Can you draw half of the toppings on each half of the pizzas?

REGENT STUDIES
Focused education on life's walk!
www.regentstudies.com

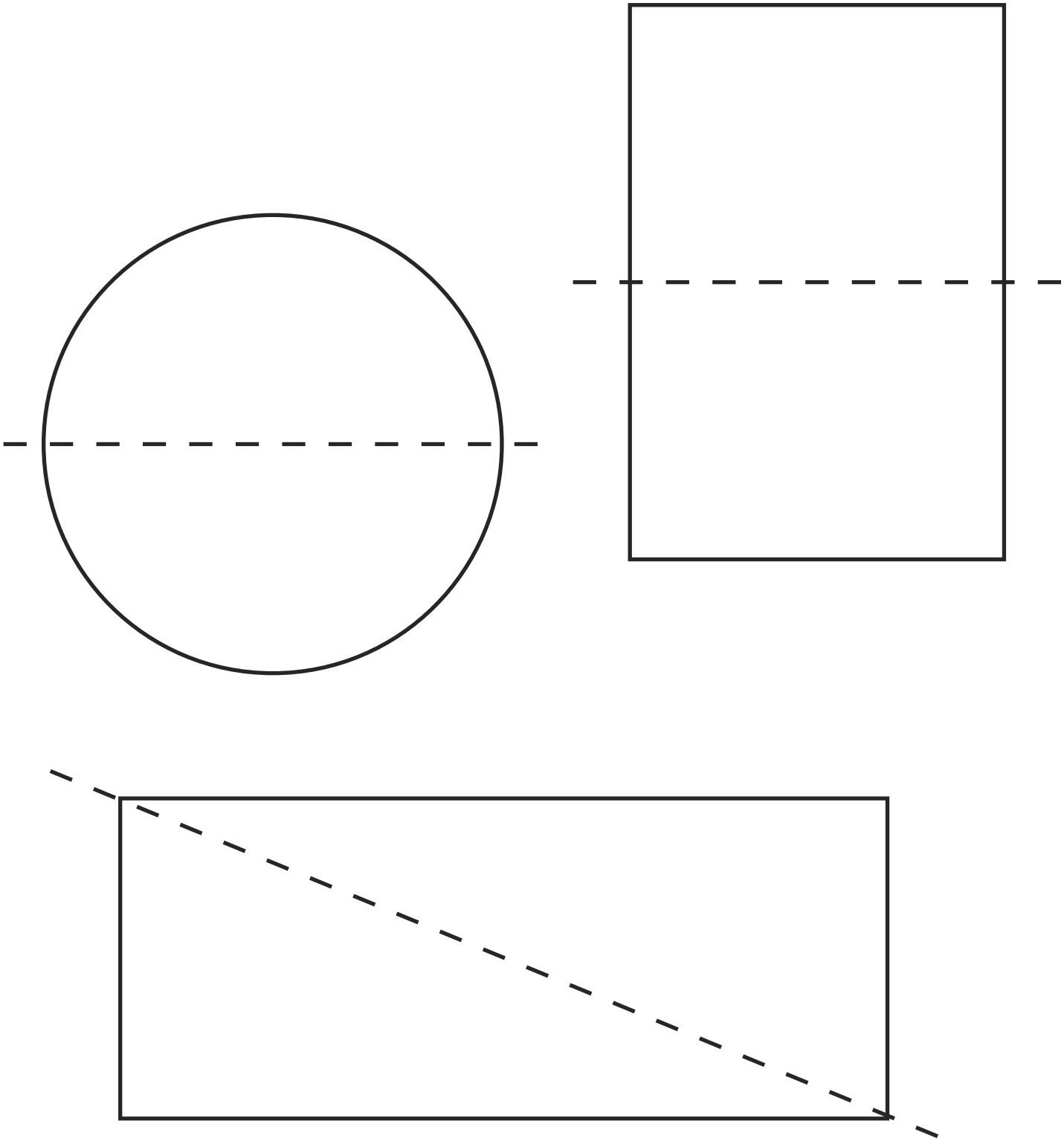

Can you colour $\frac{1}{2}$ of each shape red and $\frac{1}{2}$ of each shape green?
How much of each shape is coloured in?